BIRI AREA

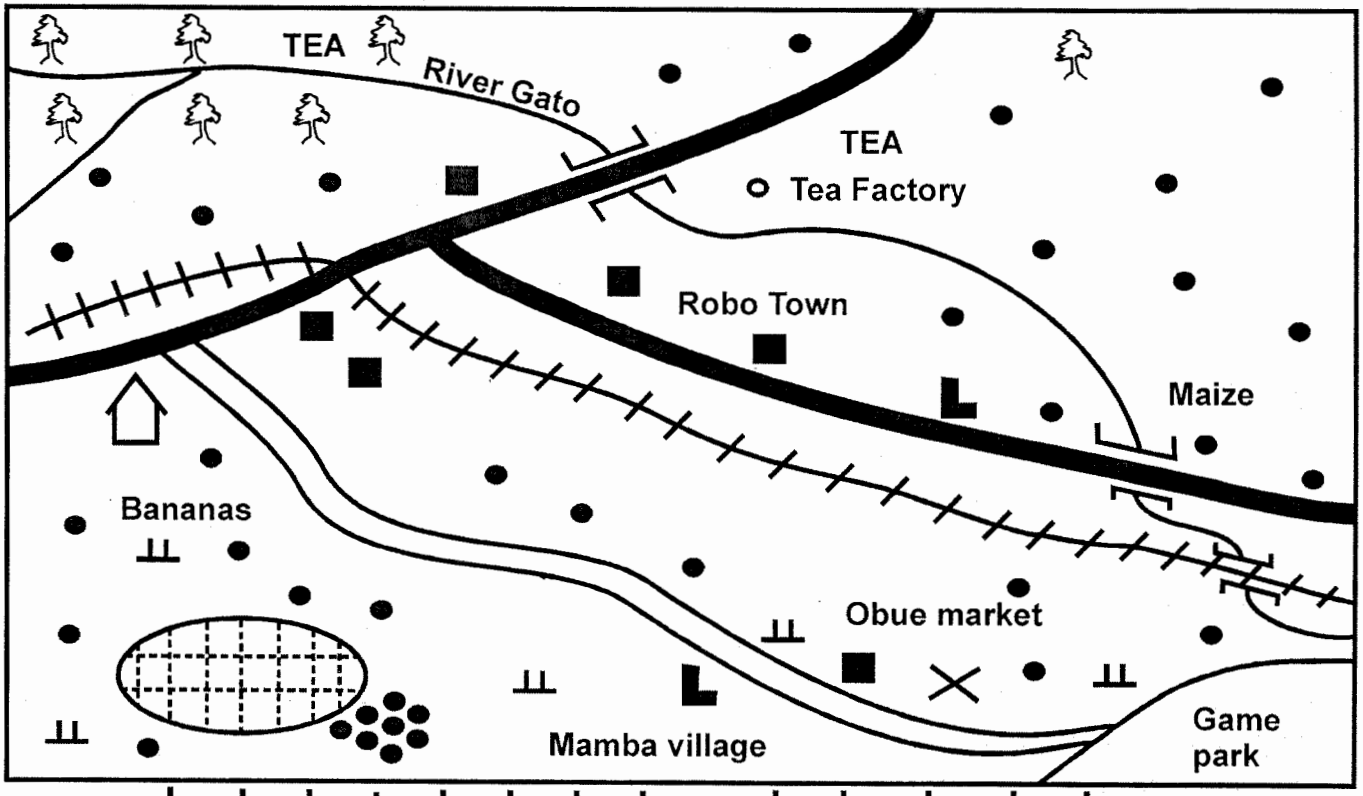

	Tourist Hotel
	Tarmac Road
	Murram Road
	Railway Line

	Build-up areas
	Settlements
	Airstrips
	Planted forest

	Sugarcane farm
	Grass
	Scrubs
	Schools

Use the map of Biri area above to answer questions 1 to 7.

1. The climatic conditions of the Northern part of Biri area is
   A. cool and dry B. hot and dry
   C. cool and wet D. hot and wet
2. The approximate distance of the murram road is
   A. 13km B. 15km
   C. 10km D. 20km
3. Tourist who visit the game park go back to the hotel using
   A. the tarmac road
   B. the railway line
   C. the airstrip
   D. the murram road
4. The people in the above area are **mainly**
   A. Muslims B. traditionalist
   C. Christians D. pagans
5. Which one of the following is **true** about the above area?
   A. There is even population distribution of people.
   B. The railway line is mainly used to transport minerals
   C. The main cash cross is tea and coffee
   D. The main source of water is borehole
6. Land in Biri area generally slopes from
   A. East to West
   B. North West to North East
   C. West to South
   D. North West to South East

7. Which one of the following shows that the Southern part of Biri area receives moderate rainfall?
A. Presence of a game park.
B. Presence of low population.
C. Presence of grass.
D. Availability of shrubs.

8. Which one of the following statements **correctly** describes the position of Africa?
A. It lies South of the Mediterranean Sea.
B. It lies to the East of the Indian Ocean.
C. It lies to the West of the Atlantic Ocean.
D. It lies North of the Equator.

9. Schools promote good behaviour among pupils through
A. maintaining school traditions
B. exchanging of cultural practices
C. taking part in music festivals
D. teaching them moral values

10. The following statements describe a traditional system of government.
(i) There were chiefs.
(ii) Rulers controlled trade.
(iii) Leadership was through hereditary.

The system described above was practised by
A. Ameru
B. Maasai
C. Nyamwezi
D. Baganda

11. Which one of the following is problem facing industries in Eastern Africa?
A. Inadequate labour in the region.
B. Overproduction of goods.
C. Lack of land to establish industries
D. Competition from imported products.

12. Which one of the following climatic regions in Africa experiences rainfall throughout the year?
A. Mediterranean climate.
B. Equatorial climate.
C. Savannah climate.
D. Temperate climate.

13. Which one of the following groups is made up of Western Bantus?

A. Akamba Pokomo	B. Ameru Aembu
C. Oromo Burji	D. Abakuria Abagusii

14. The revolution of the earth around the sun causes
A. sea waves
B. ocean currents
C. seasons
D. phases of the moon

15. The following are volcanic mountain **except**
A. Mt Elgon
B. Mt. Longonot
C. Usambara mountains
D. Mt. Suswa

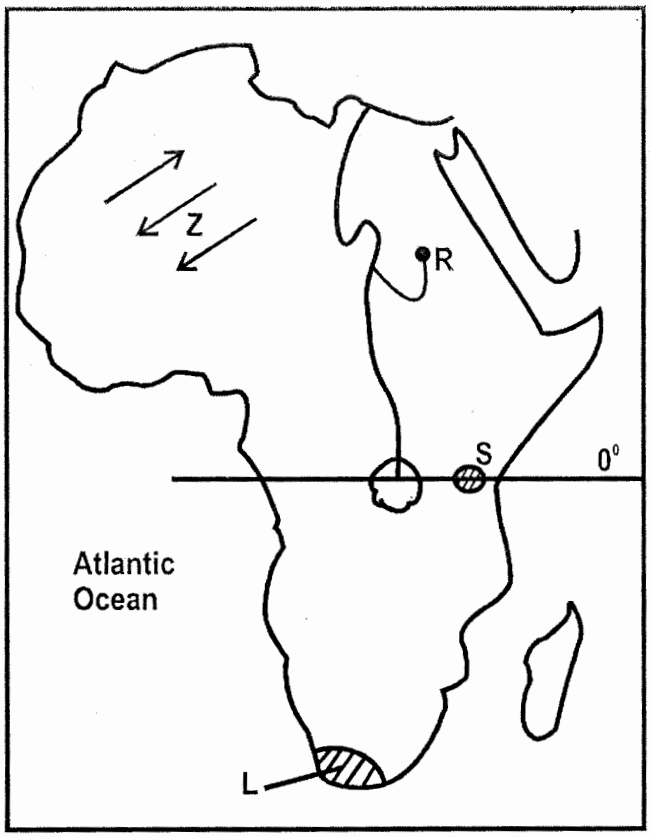

<u>Use the map of Africa below to answer questions 16 to 19.</u>

16. The climatic zone marked **L** is
A. mountaineous
B. mediterranean
C. equatorial
D. tropical

17. The lake marked **R** is called
A. L. Victoria B. L. Tana
C. L. Albert D. L. Kyoga

18. The winds marked **Z** are
A. Harmattan winds
B. Westerlies winds
C. North East monsoon winds
D. South westerly winds

19. The shaded area marked **S** has high population **mainly** due to
A. reliable amount of rainfall
B. availability of mineral resources
C. presence of large towns
D. availability of good roads in the area

20. A school routine promotes learning by
A. setting rules to be followed in a school
B. making pupils pass school tests
C. allocating time for school activities
D. teaching pupils moral values

52. The **main** problem facing mobile telecommunication in Eastern Africa is
A. theft of mobile phones
B. low levels of literacy
C. poor roads in rural areas
D. inadequate network coverage

53. Which one of the following is the coffee growing area in Ethiopia?
A. Ogaden B. Omo
C. Kaffa D. Danakil

54. The original homeland of the Luo people was
A. Barh-el-Ghazal region
B. Horn of Africa
C. Pubungu Pakwah
D. Congo basin

55. Which one of the following statements about the Kings of Buganda Kingdom is **correct**?
A. They started the planting seasons.
B. They controlled trade.
C. They made herbal medicine.
D. They were chosen by the people.

56. Which one of the following is a drainage feature in Eastern Africa?
A. Okavango Swamp.
B. Danakil depression
C. Fouta Djaton plateau
D. Lotikipi plains

57. The **largest** language group in Eastern Africa is
A. Bantu B. Nilotes
C. Cushites D. Semites

58. The person incharge of elections at a polling station is a
A. returning officer
B. polling clerk
C. commissioner
D. presiding officer

59. The arm of the government that deal with solving dispute is
A. cabinet B. judiciary
C. executive D. legislature

60. A person becomes the speaker of the county assembly through
A. elections by members of the county assembly
B. election by voters in the county
C. nomination by a political party
D. appointment by the governor

SECTION II
CHRISTIAN RELIGIOUS EDUCATION

61. Which one of the following commands was given to Adam and Eve after creation?
A. Keep the snake away from the garden of Eden.
B. Make clothes from leaves
C. Have many children to fill the earth
D. Worship no other God but me.

62. Noah accepted to build the ark because
A. he wanted to obey God's command
B. he wanted to keep the animals
C. he wanted to save his family
D. God was sending a flood

63. The son of Jacob who was sold as a slave to Egypt was
A. Benjamin B. Joseph
C. Judah D. Simeon

64. When Moses was born his mother hid him because
A. the Israelites were working as slave
B. she wanted to dedicate him to God
C. Israelite baby boys were being killed
D. he was a beautiful baby boy

65. During the exodus God led the Israelites through the desert at night using
A. a cloud
B. a strong wind
C. a rainbow
D. a pillar of light

66. The Israelites were given the ten commandments by God in order to
A. make them live holy lives
B. enable them reach the land of Canaan
C. enable them defeat their enemies
D. stop them from complaining

67. When Hannah visited Shiloh she prayed to God for
A. long life B. a son
C. wisdom D. wealth

68. The prophet sent by God to tell King David the sin of taking Uria's wife was
A. Samuel B. Ananias
C. Nathan D. Elijah

69. Which one of the following miracles was done by prophet Elisha?
A. Calling for fire from heaven
B. Walking on water
C. Multiplying fish
D. Healing Naaman

70. On the night Jesus was born his parents had gone to Bethlehem to
A. worship God
B. attend the Passover feast
C. get registered
D. visit their relatives

71. At what age was Jesus taken to the temple for dedication?
A. Eight days B. Forty days
C. Twelve years D. Twelve days

72. When John the baptist saw Jesus he called him
A. the lamb of God
B. the light to the gentiles
C. the king of the Jews
D. the eternal father

73. Which one of the following disciples of Jesus was a tax collector?
A. Philip B. Matthew
C. Thomas D. Nathaniel

74. Which one of the following parables of Jesus teaches Christians to be humble when praying?
A. The friend at midnight.
B. The ten young women.
C. The two house builders.
D. The Pharisee and tax collector

75. Jesus taught his disciples to store their riches in
A. safe places B. their hearts
C. banks D. heaven

76. The demon possessed man was healed by Jesus at
A. Gerada B. Bethsaida
C. Cana D. Nain

77. Which one of the following events took place when Jesus was praying at the garden of Gethsemane?
A. A star appeared in the sky.
B. A cloud covered Jesus.
C. An angel came down to him.
D. Moses and Elijah appeared.

78. What were the disciples doing in Jerusalem when they were filled with the Holy Spirit?
A. They were fasting.
B. They were praying.
C. They were sleeping.
D. They were preaching.

79. Paul was known as the apostle to the gentiles because
A. he preached to non Jews
B. he performed miracles
C. he persecuted Christians
D. he was a tent maker

80. Ananias and Sapphirah were punished by God because
A. they sold their property
B. they committed adultery
C. they worked on a Sabbath
D. they lied to the Holy Spirit

81. Which one of the following books of the New Testaments is a gospel?
A. Acts B. Ephesians
C. Mark D. Jude

82. People performed libations in traditional African communities in order to
A. share with the dead
B. worship ancestors
C. teach moral values
D. help the needy

83. Which one of the following is a common belief both in traditional African and Christian communities?
A. There is life after death.
B. God lives in heaven.
C. Holy people will resurrect.
D. Jesus will come again.

84. In traditional African communities children are named after their relatives in order to
A. please their parents
B. make the children famous
C. keep the family lineage
D. teach them moral values

85. Which one of the following specialists lead in offering sacrifices in traditional African societies?
A. Herbalist
B. Priest
C. Magician
D. Medicine man

86. Salome a standard seven girl helped an old woman carry a heavy basket. She demonstrated the value of
A. humility B. courage
C. patience D. kindness

87. Children are advised to respect their parents because
A. this is what God requires
B. their parents pay their school fees
C. their parents are old
D. their parents love them

88. Which one of the following is the **best** activity for Christians to do when they have free time?
A. Visiting the sick.
B. Attending parties.
C. Playing games.
D. Reading newspapers.

89. Christians donate food to famine victims in order to
A. obey the laws of the country
B. do the will of God
C. get rid of excess food
D. become known in the society

90. Christianity in Kenya was introduced by
A. Arabs
B. slave traders
C. African chiefs
D. European Missionaries

21. Below are statements about a town in Eastern Africa.
(i) It is the headquarter of a region body.
(ii) It is located in rich agricultural area.
(iii) It is served by a railway line

The town described above is
A. Jinja
B. Arusha
C. Mombasa
D. Dodoma

22. Which one of the following game parks is **correctly** matched with the country it is found?

A.	Murchison falls	Kenya
B.	Amboseli	Ethiopia
C.	Selous	Tanzania
D.	Omo	Uganda

23. Desert experienced high daytime temperature because
A. they have cloudless skies
B. they experience strong winds
C. they have little vegetation
D. they have large area covered by sand

24. The Agiriama people fought the British during the colonial period because
A. they had strong leaders
B. they had a well trained army
C. they made their own weapons
D. they wanted to preserve their independence

25. The **main** type of coffee growing in Uganda is
A. Arabic
B. Robusta
C. Ruiru eleven
D. non of the above

26. Three of the following statements about the migration of the Abagusii people are correct. Which one is **not**?
A. They were looking for better pastures.
B. They settled in highland areas.
C. They entered Eastern Africa from the West.
D. They migrated due to overpopulation.

27. Which one of the following groups of fish are caught in Lake Victoria?
A. Tuna and mullet.
B. Kingfish and eel.
C. Tilapia and Nile perch.
D. Parrot fish and tuna.

28. The following are statements about a relief region in Africa.
(i) It covers large areas of Eastern and Southern Africa.
(ii) Average altitude is 900 metres.
(iii) It is almost flat at the top.

The relief region described above is
A. highland region
B. Rift valley region
C. Coastal lowlands
D. plateau region

29. Kenyan citizens practise patriotism in order to
A. show concern for their country
B. obey the laws of the country
C. earn their living
D. be respected by leaders

30. A group of people who are born almost at the same time form
A. a clan
B. a family
C. an age group
D. a community

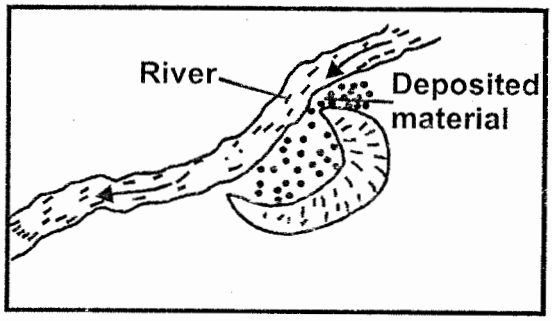

Use the diagram below to answer questions 31.

31. The diagram illustrated above shows the formation of
A. a delta
B. an ox-bow lake
C. an estuary
D. a tarn lake

32. Which one of the following statements about Haile Sellasie is **correct**?
A. He led his country to independence.
B. He formed political parties in Ethiopia.
C. He promoted the use of Kiswahili.
D. He participated in forming organization of African Unity (OAU).

33. The **main** reason why air transport is **not** commonly used in Eastern Africa is that
A. it is expensive
B. it has many accidents
C. countries lack good airports
D. goods cannot be carried by air

34. John a standard six pupils was forced to do homework during break time. The type of human right he was denied was
A. freedom of expression
B. freedom of movement
C. freedom of association
D. freedom of opinion

35. Mountains that form due to twisting of underneath rock are
A. fold mountains
B. block mountains
C. residual mountains
D. volcanic mountains

36. The following are requirements for growing a certain crop.
(i) Soil which need not to be very fertile.
(ii) Rainfall of about 680mm and 1200mm.
(iii) A sunny dry period during harvest.
The requirements listed above favour the growing of
A. sugarcane B. coffee
C. bananas D. sisal

37. Which one of the following Island nations are found in the Indian Ocean?
A. Madagascar and Cape Verde.
B. Seycheles and Sao Tome and Principe.
C. Comoros and Mauritius.
D. Cape Verde and Seycheles

38. People are encouraged to live in peace in the society in order to
A. be rewarded by the government
B. enable the country to develop
C. enable people live in urban areas
D. set good examples in the society

39. Which one of the following groups is made up of communities that resisted European colonial rule?

A. Maasai Ameru	B. Abawanga Akamba
C. Abagusii Baganda	D. Agikuyu Maasai

40. Which one of the following rivers does **not** have an inland drainage?
A. River Omo
B. River Ewaso Nyiro
C. River Nzoai
D. River Limpopo

41. Beef farming in both Kenya and Tanzania is faced by the problems of
A. inadequate pasture in the dry season
B. inadequate market for beef products
C. poor roads in grazing area
D. lack of labour in beef ranches

42. What will be the time in Mbandaka 18°E when the time in Berbera 46°E is 10.30am?
A. 2.52pm B. 2.52pm
C. 8.20am D. 9.00pm

43. The method used to transport soda ash from lake Magadi is
A. water transport
B. air transport
C. road transport
D. railway transport

44. Which one of the following is a secondary need in a family?
A. Food B. Television
C. Clothes D. Shelter

45. Days and nights on earth are caused by
A. rotation of the earth
B. deflection of winds
C. revolution of the earth
D. movement of the moon

46. Which one of the following European nations did **not** have a colony in Eastern Africa?
A. France B. Italy
C. Britain D. Portugal

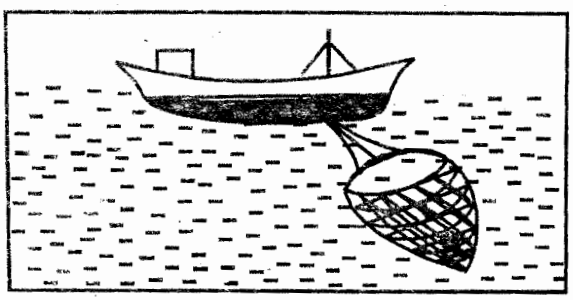

<u>The diagram below shows a fishing method.</u>

47. The fishing method illustrated in the diagram above is
A. trawling method
B. long lining method
C. purse seining method
D. net drifting method

48. Which one of the following countries does **not** experience desert climate?
A. Mauritania B. Niger
C. Nigeria D. Sudan

49. The **main** importance of banana growing in Uganda is that
A. roads have been built in growing areas
B. they have led to growth of towns
C. they provide people with staple food
D. they are used to make livestock feeds

50. Which one of the following people is involved in external trade?

A.	Jerctich	Sells clothes at a open air market.
B.	Ombati	Import rice from Asian countries.
C.	Chacha	Makes furniture at a local market.
D.	Nyawira	Sells maize to a flour mill in Nakuru.

51. Which one of the following statements about planted forest is not **correct**?
A. Trees provide pulp for paper making.
B. Trees take more than 30 years to mature.
C. Trees are grown in straight rows.
D. Trees provide timber for furniture making.