COMPETENCY BASED CURRICULUM

GRADE 3-YEAR 2020

INTEGRATED LEARNING AREAS

Name_____

Learners Number [| | | |]

Gender: Boy [ ] Girl [ ]

County Name_____ County code [| |]

Sub -County Name_____ Sub-county code [| | |]

School Name _____ School code [| | |]

ASSESSMENT RUBRICS

The teacher to fill the grid below after marking the learner's work.

SUBJECTS	Exceeds expectation	Meets expectation	Approaching expectation	Below expectation
HYGIENE/NUTRITION				
ENVIRONMENTAL ACTIVITIES				
C.R.E				
MOVEMENT & CREATIVE				

HYGIENE AND NUTRITION.

1. We should _____alot of water.

2. A pupil should sit_____when learning.

3. Growing children should do _____to keep their bodies healthy.

Draw these pictures.

4. A bed

5. A plate

6. A table

7. A bicycle

8. We eat food to make us_____ and healthy.

9. A person who teaches learners is called a_____

10. We use _____to clean the toilet.

11. I use _____ and brush to clean my teeth.

Name these pictures.

12.

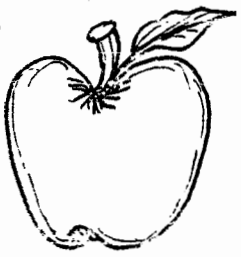

13.

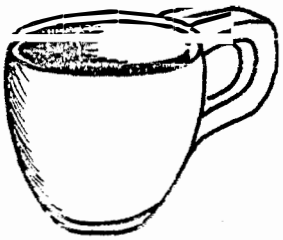

_____ _____

14.

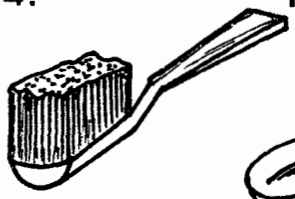

15.

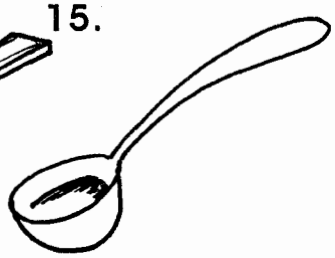

_____ _____

16. The food we eat in the morning is called_____

17. Holes in our teeth are called _____ _____

18. When I clean the house I put dirt in the _____

19.

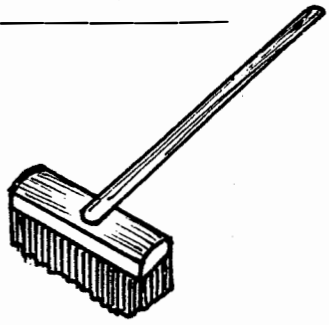

This is a

_____

20. A panga is used to _____ branches.

ENVIRONMENTAL ACTIVITIES

Name the weather symbols below.

1.

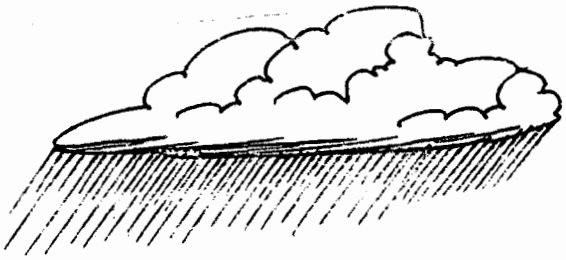

_____

2.

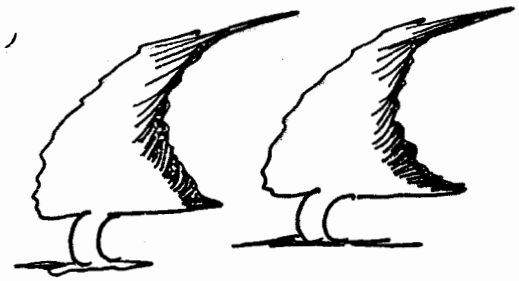

_____

3. There are _____season in our area.

4. A _____prepares his shamba during the dry season.

5. During the _____season we wear gumboots.

Draw the pictures.

6. Two trees

7. An orange

8. The soil that is good for farming is _____soil.

9. Alot of sunshine brings _____

10. When it is very dry _____ do not get grass to eat.

11. We harvest crops during the _____season.

Name these pictures.

12.

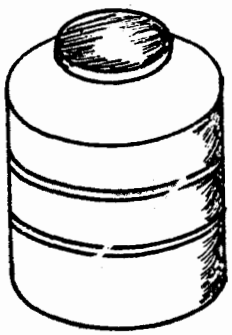

_____

13.

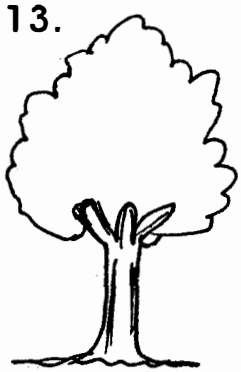

_____

14.

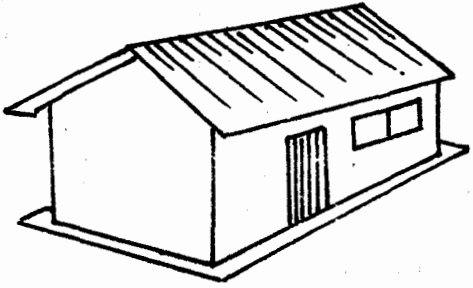

_____

15. Our school is called_____

RELIGIOUS ACTIVITIES.

1. We are created in the image of_____

2. Christians worship God in _____

3. Jesus mother was called _____

4. Jesus loved _____ disciples than others.

Name these pictures.

5. 6.

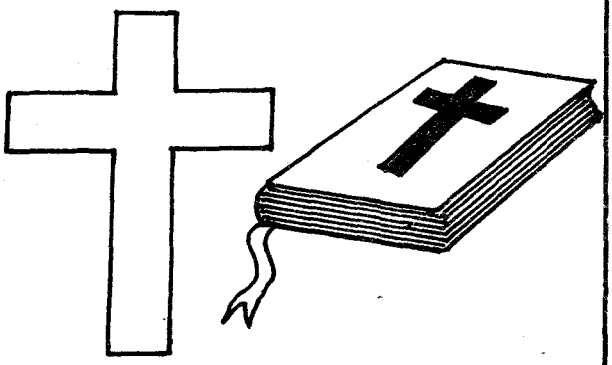

_____ _____

7. The earthly father of Jesus was a_____

8. The_____commandments were given to Moses.

Name two animals you know.

(a) _____

(b) _____

MOVEMENT AND CREATIVE ACTIVITIES.

1. In _____we sing the national Anthem on Fridays.

2. Draw the Kenyan flag and colour it. **(3 marks)**

3. Name two games played in school. **(2marks)**
(a) _____
(b) _____

4. **Draw two instruments used when singing and colour them.**

(a) **(b)**

5. A hut is thatched with _____

6. A rope is made of_____

(10 marks)