COMPETENCY BASED CURRICULUM

GRADE 1 -YEAR 2020

MATHEMATICAL ACTIVITIES

Name_____ _____

Learners Number | | | | | |

Gender Boy ☐ Girl ☐

County Name_____ County code | | |

Sub -County Name_____ Sub-county code | | | |

School Name _____ School code | | | |

ASSESSMENT RUBRICS

The teacher to fill the grid below after marking the learner's work.

	Exceeds expectation 4	Meets expectation 3	Approaching expectation 2	Below expectation 1
Scoring marks				

Underline the shapes which are the same.

1.

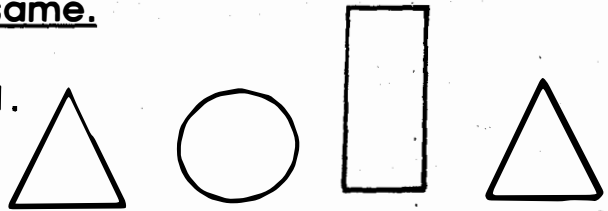

A B C D

2.

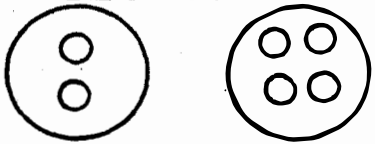

Which has more?

A B. _____

3.

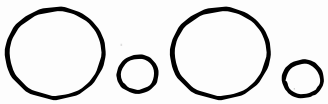

Complete the pattern

_____ _____

4.

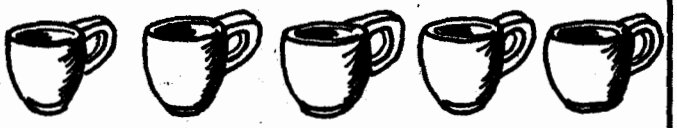

Count and write

_____

5. 45 is _____tens _____ones

6. 23 is _____tens _____ones

Write the missing number.

7. 2, 3, 4, _____6

8. 3, 5, 7, _____

Add

9. 7 + 2 =_____

10. 2 + 8 =_____

11. 3
+6
_____

12. 5
+5
_____

13. ☐ + 3 = 10

14. ☐ +4 = 8

Take away

15. 3 take away 2 is _____

16. 8 take away 5 is _____

17. 11 - 6 =_____

18. 9 - 7 = _____

19. 7
-2
_____

20. 4
-6
_____

21. Which one is longer?

_____A

_____ B

22.

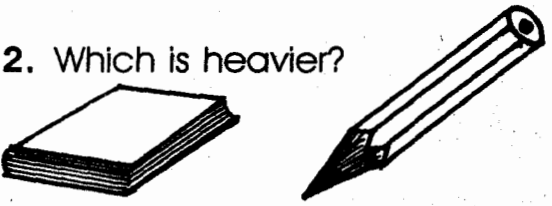

Which is heavier?

book pencil _____

23.

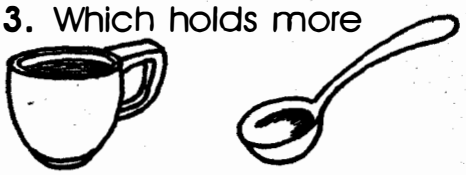

Which holds more

A B. _____

24.

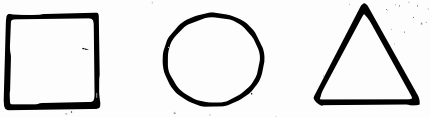

Circle a circle

25.

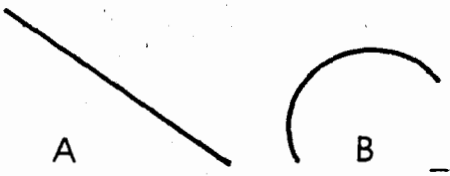

Which is a straight line?

A B _____