MONITORING LEARNER'S PROGRESS
GRADE 3 - END OF TERM 1 - YEAR 2020
MATHEMATICAL ACTIVITIES

Name_____

Learners Number [ ][ ][ ][ ][ ]

Gender Male [ ] Female [ ]

County Name_____ County code [ ][ ][ ]

Sub -County Name_____ Sub-county code [ ][ ][ ]

School Name _____ School code [ ][ ][ ][ ]

Exceeds expectation	Meets expectation	Approaching expectation	Below expectation

1. **Fill in the place value chart**

	Hundreds	Tens	Ones
(a) 146	_____	_____	_____
(b) 213	_____	_____	_____
(c) 500	_____	_____	_____
(d) 92	_____	_____	_____

2. **Write the ordinal numbers.**

(a) March is the _____ month of the year.

(b) Sunday is the _____ day of the week.

(c) There are _____ months in a year.

3. **Circle the greater number.**

(a) 216 213

(b) 406 510

(c) 918 920

4. **Work out**

What is a half of

(a) 18 _____

(b) 10 _____

(c) 6 _____

(d) 4 _____

5. **Which number comes after**

(a) 92 _____

(b) 86, _____

(c) 49, _____

6. **Colour a $^1/_2$**

(a)

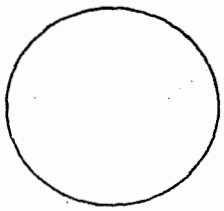

(b)

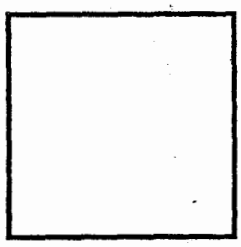

(c)

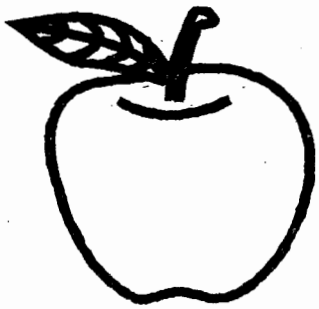

7. **Add**

(a) 100 + 206 = _____

(b) 92 + 7 = _____

(c) 13 + 42= _____

(d) 328 + 11 = _____

(e) 428 + 40= _____

8. Who is taller?

(a) A 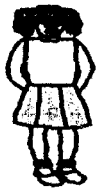 B 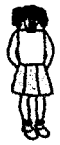 _____

(b) A 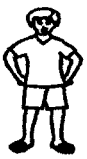 B 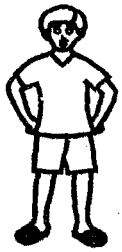 _____

9. Subtract

(a) 705 - 5=_____

(b) 460 - 50=_____

(c) 97 - 90=_____

(d) 18 - 9=_____

(e) 120 - 20 =_____

10. Name these figures

(a) 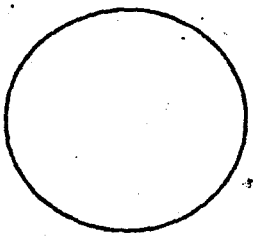

_____

(b) 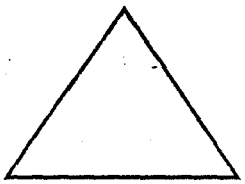

_____

(c) 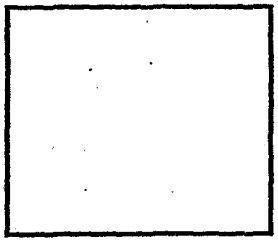

_____

(d) 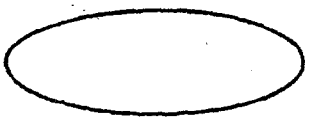

_____

(e) 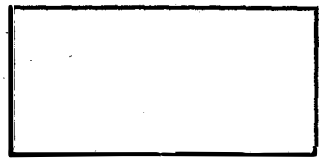

_____

11. Ouma had 400 sweets, while his sister Janet had 202 sweets. How many sweets did they have altoghether?_____

12. Caleb had 186 biscuits, he gave 80 biscuits to his son Job. How many sweets was he left with?

_____

13.

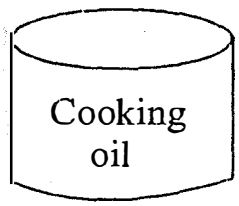

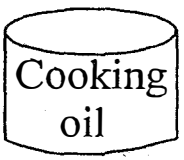

Which one weighs more?

A B

4kg packet 2kg packet

14. **Fill in the gaps**

(a)

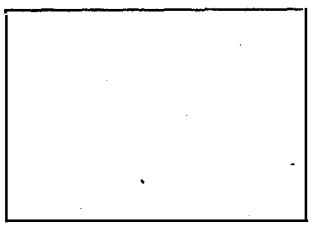

_____ edges

_____ corners

(b)

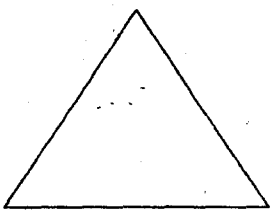

_____edges

_____corners

15. **Two boys have**

_____legs

_____heads

_____hands

_____mouths

16. **Multiply**

(a) 2 x 2 =_____

(b) 2 x 4=_____