STANDARD SEVEN

SOCIAL STUDIES AND RELIGIOUS EDUCATION

Time:2 hours 15 minutes

PART I: SOCIAL STUDIES

OTIADO AREA

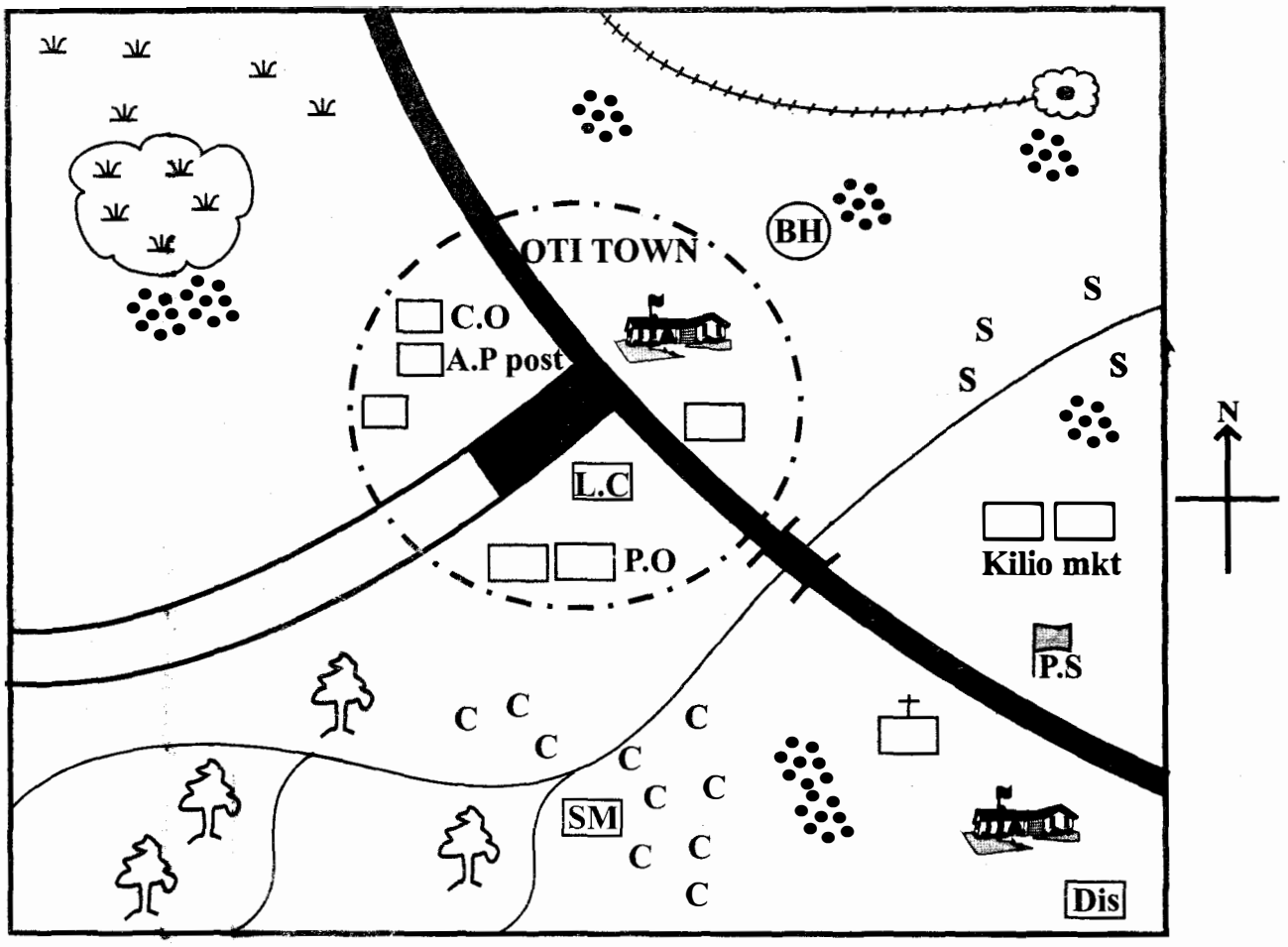

SCALE 0 1 2 3 4 5 6 7 8 9 10 11 12 13 14 15 16 17 Km

KEY:

	Forest		Quarry		School
CCC	Coffee		Scrubs	C.O	County offices
	Paddy field	BH	Bore hole		Settlements
S.M	Saw mill		River & bridge	Mkt	Market
	Permanent buildings	P.O	Post office	P.S	Police station
	Tarmac road	DIS	Dispensary		Church
	Murram road	L.C	Law courts	SSS	Sorghum
	Railway line				

Study the map of Otiado Area above and use it to answer questions 1 to 7.

1. Which crop is grown in the North Western side of Otiado Area?
   A. Cotton
   B. Sorghum
   C. Tea
   D. Rice

2. Oti town has grown to its present size **mainly** because of:-
   A. presence of a county office
   B. presence of a road junction
   C. good climate
   D. presence of law courts

3. Which one of the following economic activities is **not** carried out in Otiado Area?
   A. Mining
   B. Saw milling
   C. Fishing
   D. Crop farming

4. Which of the following facilities is urgently needed in Oti town?
   A. Hospital
   B. A secondary school
   C. A church
   D. A stadium

5. River Otiado rises from _____
   A. South West
   B. North East
   C. South East
   D. North West

6. Otiado Area is headed by a: _____
   A. Sub- county commissioner
   B. Governor
   C. Chief
   D. District officer

7. Which soils are **likely** to be found around the saw mill?
   A. Black cotton soils
   B. Alluvial soils
   C. Sandy soils
   D. Red volcanic soils

8. Which one of the following communities does **not** belong to the river- lake nilotes of Sudan?
   A. Dinka
   B. Shilluk
   C. Jopadhola
   D. Anuak

9. The following statements are true about latitudes. Which one is **not**?
   A. They run from West to East
   B. They are equal in length
   C. They are parallel to each other
   D. They are a hundred and eighty in total

10. Interaction between the Agikuyu and the Maasai before the 19th century was **mainly** through:-
    A. war
    B. sports
    C. trade
    D. intermarriage

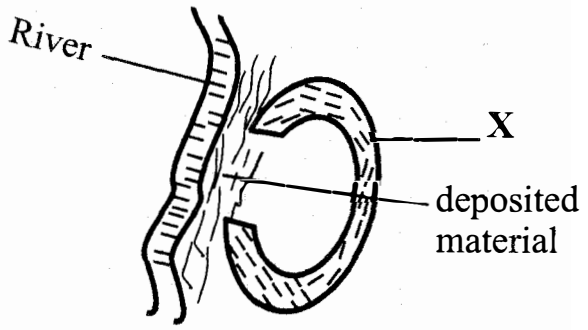

Study the diagram below and use it to answer questions 11 to 13

11. The lake marked **X** was formed through a process called?
    A. Glaciation
    B. Volcanicity
    C. Wind action
    D. Deposition

12. Which one of the following lakes was **not** formed in the above way?
    A. L. Kyoga
    B. L. Kanyaboli
    C. L. Utange
    D. L. Bilisa

13. Which one of the following reasons **least** made the Bantus to migrate from Congo forest?
B. Population pressure
B. Need for fertile land for farming
C. Search for pastures for their animals
D. Internal conflicts

14. The following are responsibilities of parents at home **except**;
A. copying good behaviour from their children
B. guiding and counselling their children
C. providing basic and secondary needs
D. providing security at home

15. Below are statements about a mineral mined in Kenya.
i) It is mined on the floor of the Rift valley
ii) It is white in appearance
iii) It is used as a soap or filter
The mineral described above is _____
A. soda ash
B. diatomite
C. limestone
D. flourspar

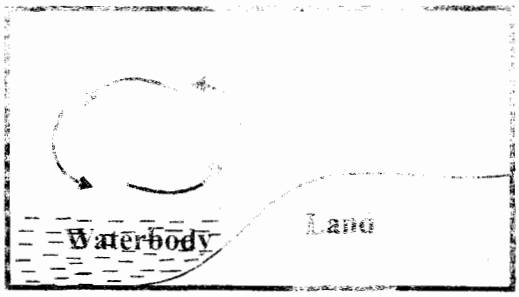

Study the diagram below and use it to answer questions 16 and 17

16. The diagram illustrates the formation of: _____
A. Frontal rainfall
B. Sea breeze
C. Covectional rainfall
D. Land breeze

17. Which one of the following towns in Eastern Africa does **not** experience the above occurrence?
A. Addis Ababa
B. Dar- es- salaam
C. Mombasa
D. Mwanza

18. Which one of the following countries of Africa is **not** landlocked?
A. Zimbabwe
B. Chad
C. Ethiopia
D. D.R.C

19. Which one of the following commodities is imported into Kenya in large quantities?
A. Flowers
B. Meat
C. Petroleum
D. Coffee

20. Which one of the following statements is true about the position of Africa? It is to the___
A. West of the Atlantic ocean
B. East of the Indian ocean
C. South of Europe
D. North East of Asia

21. The sun rises earlier in Nairobi, Kenya than Accra, Ghana because:-
A. Accra is to the East of Nairobi
B. The earth rotates from West to East
C. Nairobi is near the equator
D. Nairobi is at a higher altitude

22. The following trees are **likely** to be found in the equitorial rainforests **except**;
A. Pine
B. Ebony
C. Mahogany
D. Oak

23. The following are some practices that were carried out by our ancestors. Which one should be done away with?
A. Use of elders to settle disputes
B. Male circumcision
C. Traditional wedding ceremonies
D. Wife inheritance

24. Which one of the following is **not** a form of child abuse?
A. Asking children to work for money
B. Sending children to a boarding school
C. Denying children food when they misbehave
D. Locking children in the house the whole day

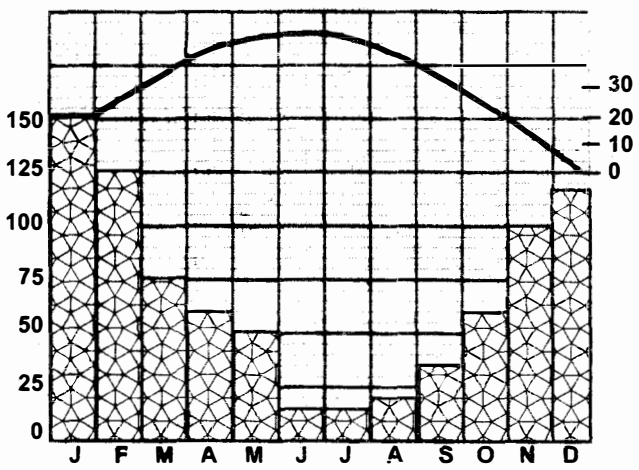

Study the graph below and use it to answer questions 25 to 26.

25. Which one of the following statements **correctly** describes the climate of the above town?
A. There is high rainfall when the temperatures are low
B. The town has one dry season
C. Temperatures are high throughout the year
D. The town has two wet seasons

26. The above graph represents _____ climate.
A. equitorial
B. desert
C. mediterranean
D. temperate

27. Who among the following traditional leaders resisted the British colonial rule in Kenya?
A. Masaku
B. Koitalel Arap Samoei
C. Nabongo Mumia
D. Oloibon Lenana

28. Peace in a country can be undermined by:-
A. obedience of the law by all citizens
B. tolerating others
C. dialogue
D. disrespecting other people's religion

29. The headquarters of Inter-Governmental Authority on Development (IGAD) are located at ___
A. Djibouti
B. Arusha
C. Nairobi
D. Addis Ababa

30. The smallest mainland country in Africa is _____
A. Djibouti
B. Seychelles
C. Gambia
D. Burundi

31. The following are factors influencing the climate of a place. Which one influences the climate of the horn of Africa and Axim in Ghana?
A. Winds
B. Relief
C. Attitude
D. Nature of the coastline

32. The early visitor to Eastern Africa who was sent to look for Dr. David Livingstone was?
A. H.M Stanely
B. Vasco da Gama
C. Seyyid Said
D. John Speke

33. Which one of the following Eastern African countries was **never** colonized?
A. Uganda
B. Ethiopia
C. Somalia
D. Tanzania

34. The school routine is important because it;
A. helps to maintain discipline.
B. summarizes the aims and beliefs of a school.
C. enables the school to run smoothly.
D. is prepared by the headteacher.

35. Which one of the following plateaus is found in Angola?
A. Fouta Djallon
B. Bie
C. Jos
D. Jabel Abyad

36. The capital city of the largest Island country in Africa is located at _____
A. Antananarivo
B. Victoria
C. Moroni
D. Port Loais

37. Which one of the following statements is **true** about revolution of the earth?
A. It takes 24 hours
B. It causes day and night
C. It is the movement of the sun around the earth
D. It causes the four seasons

38. The following are cultural artefacts **except**;
A. drum
B. guitar
C. spear
D. guords

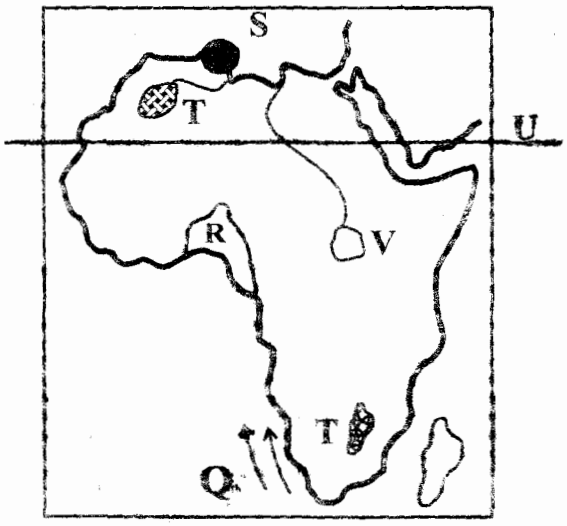

Study the map of Africa below and use it to answer the questions that follow

39. The ocean current marked **Q** causes dry conditions in the _____ region
A. Sahara
B. Kalahari
C. Chalbi
D. Namib

40. The capital city of the country marked **R** is located at _____
A. Lagos
B. Abuja
C. Luanda
D. Dakar

41. The imaginary line marked **U** is called _____
A. Arctic circle
B. Tropic of Capricorn
C. Tropic of Cancer
D. Antarctic

42. The mountains marked **T** were formed through a process called _____
A. folding
B. faulting and uplifting
C. erosion
D. volcanicity

43. The lake marked V was formed through a process called _____
A. downwarping
B. faulting
C. glaciation
D. volcanicity

44. How many women representatives are there in the national assembly?
A. 40
B. 16
C. 47
D. 290

45. The Kabaka of the Buganda kingdom ruled with the help of a chief justice whose title was ____
A. Mganwe
B. Omulamuzi
C. Lukiiko
D. Omuwanika

46. Which one of the following is an economic reason for the scramble and partition of Africa?
A. To spread Christianity
B. To abolish slave trade
C. To settle their surplus population
D. To search for markets for their finished goods

47. The Trans- Africa Highway begins in Mombasa and ends in ____
A. Tunis
B. Algiers
C. Lagos
D. Cairo

48. The **main** problem facing tourism industry in Eastern Africa is ____
A. poor transport network
B. insecurity
C. poaching
D. inadequate tourist hotels

49. The following are benefits of democracy in a country. Which one is **not**?
A. People are treated fairly
B. National resources are shared equally
C. People can remove bad leaders from government
D. Citizens are grouped according to their tribe

50. Miambo woodland and Lambwe valley in Kenya are sparsely populated because they are:-
A. under developed
B. extremely dry areas
C. tsetsefly infested
D. mining areas

51. The government of Kenya is trying to reduce the problem of traffic congestion by:-
A. building by- pass roads
B. encouraging people to use public vehicles
C. introducing large capacity vehicles
D. building industries in the rural areas

52. The party that led Tanganyika to independence was _____
A. Tanganyika People's Party (T.P.P)
B. Tanganyika African National Union (TANU)
C. Tanganyika African Association (T.A.A)
D. United Tanganyika Party (U.T.P)

53. African socialism is a national philosophy that was introduced by Jomo Kenyatta and _____
A. Tom Mboya
B. James Gichuru
C. Oginga Odinga
D. Daniel Moi

54. Nomination of members of parliament in Kenya is done by _____
A. the I.E.B.C
B. president
C. political parties
D. speaker

55. Which one of the following mountains below was formed when land between faults uplifted?
A. Mt. Longonot
B. Mt. Menengai
C. Mt. Kenya
D. Danakil Alps

56. Which one of the following groups of industries consists of services industries only?

A. Vehicle assembly
Meat canning
Watch repair

B. Cement making
Glass making
Cigarette making

C. Banking
Insurance
Watch repair

D. Leather tanning
Tobacco curing
Sugar refining

57. Most road accidents on Kenyan roads are caused by;
A. too many vehicles
B. careless road users
C. lack of road signs
D. corrupt police officers

58. The chief legal advisor to the government is the _____
A. Chief Justice
B. Attorney General
C. D.C.I
D. Deputy president

59. Three of the following are functions of the council of elders except;
A. treating the sick
B. controlling community customs
C. settling disputes
D. making laws

60. Kenya became a republic on _____
A. 12th Dec 1963
B. 1st June 1963
C. 1st June 1964
D. 12th Dec 1964

SECTION B

CHRISTIAN RELIGIOUS EDUCATION

61. According to Genesis 1: 26, why is man special
A. He was created in God's own image
B. He was created first
C. He was created last
D. He was created by God

62. God commanded man to do all the following in the garden of Eden **except**;
A. be fruitful and increase in number
B. fill the earth and subdue it
C. eat anything in the garden
D. rule over the fish and the birds

63. During the creation of man, God used the words, 'Let us' He was referring to ___
A. The Holy trinity
B. Holy spirit and the saints
C. Jesus and the angels
D. Jesus and the saints

64. According to the African Traditional Society, God is ____
A. trinity
B. the provider
C. in heaven
D. jealous

65. What was the importance of fork tales to children in African Traditional Society?
A. To entertain them
B. For amusement
C. To teach them good morals
D. To make them sleep

66. "I find no reason to condemn this man." Luke 23: 4. Who said this during Jesus trial?
A. Herod
B. Annas
C. Caiaphas
D. Pilate

67. The prophet who was sent to David after he took Uriah's wife was _____
A. Elisha
B. Jeremiah
C. Elijah
D. Nathan

68. The physically handicapped man at the beautiful gate in Jerusalem was healed by:
A. Peter and John
B. John and James
C. Thomas and John
D. Peter and Andrew

69. Who replaced Judas after his death?
A. Barabbas
B. Mathias
C. Joseph
D. Nathan

70. A Christian can start a new life when he/ she ____
A. goes to church everyday
B. calls upon God's name in prayers
C. marries someone he/ she loves
D. believes in God and is baptized

71. One who dies for his Christian faith is called a ___
A. christian
B. martyr
C. reformer
D. disciple

72. God gave Adam and Eve another son to replace Abel. He was called _____
A. Enoch
B. Seth
C. Ham
D. Abraham

73. "Faith without action is dead." James 2: 17. Who said these words?
A. James
B. Paul
C. Peter
D. Jesus

74. Which of these parable did Jesus use to teach about repentance and forgiveness. The ____
A. good Samaritan
B. lost coin
C. lost son
D. lost sheep

75. The **best** way in which Christians can improve their talents is by ____
A. sharing work with others
B. avoiding other people
C. praying everyday
D. being envious of others

76. The meal that Jesus shared last with His disciples is called _____
A. last supper
B. final meal
C. Christ's body
D. Holy supper

77. Happy are the peacemakers, they will ___
A. be comforted
B. be called God's children
C. see God
D. inherit the earth

78. Who among the following said that the new covenant would be written in people's heart ?
A. Isaiah
B. Jeremiah
C. Hosea
D. Micah

79. Who was the father - in - law of Jacob?
A. Isaac
B. Bethuel
C. Jethro
D. Laban

80. Priscilla and Aquilla worked as ____
A. tent makers
B. tax collectors C. shepherds
D. cerpenters

81. Who annointed the second king of Israel?
A. Jesse
B. Zadok
C. Samuel
D. Nathan

82. In Traditional African Society children underwent ____ to become adults
A. initiation
B. naming
C. matrimony
D. rebirth rituals

83. Which of the following is a place where orphans are cared for?
A. Undugu society
B. Little sisters for the poor
C. Nyumba ya Huruma
D. Nyumba ya wazee

84. The **only** historical book in the New Testament is _____
A. Genesis
B. Acts
C. Revelation
D. Hebrews

85. Which of the following is a gift of the Holy spirit?
A. Faith
B. Humility
C. Faithfulness
D. Joy

86. Which one of the following is a Christian value?
A. Wealth
B. Mercy
C. Pride
D. power

87. Who was led by the Holy spirit to preach to the Ethiopian Eunuch?
A. Paul
B. Peter
C. James
D. Philip

88. Which one of the following words were said by Jesus while on the cross?
A. Peace be with you
B. I am the true shepherd
C. Father forgive them
D. You will betray me

89. Which miracle shows that Jesus is the light of the world?
A. Raising Jairus' daughter
B. Healing the paralysed man
C. Healing the demon possessed man
D. Healing of the blindman

90. On your way home from school you find two standard four pupils fighting. What is the **best** action to take immediately?
A. Report to the teacher
B. Help the weaker one
C. Separate them
D. Report to their parents

SECTION B

ISLAMIC RELIGIOUS EDUCATION

61. Which surah talks about the fig and olive trees?
A. At-Tyn
B. Asr
C. Fatiha
D. Al – Lahab

62. Surah Al-Alaq puts emphasis on ___
A. knowledge
B. Ibaadah
C. brotherhood
D. the last day

63. "We have indeed created man in the best moulds." This verse is taken form surah ___
A. Al – Lahab
B.Alaq
C.Al – Fatiha
D. At – Tyn

64. The shortest surah in the Qur'an contains ___ verses.
A. 3 B. 6
C. 5 D. 2

65. Which surah teachers us that Allah is the one and only God?
A. Al - Lahab B. Asr
C. Al Fiyl D. Al Ikhlas

66. According to the Holy Qur'an, Abu Lahab has been cursed by Allah mainly because he _____
A. had planned for the boycott of Muslims
B. went from door to door speaking against Islam
C. placed thorns on the path of the Prophet to hurt him
D. Abused the Prophet during the sermon to hurt him

67. Muslim can misuse his money when he
A. gives zakah
B. gives to a beggar
C. spends it on gambling
D. lends to friends

68. The Arabic word amanah means _____
A. giving B. send
C. trust D. respond

69. Rajab your deskmate has lost your pen. As a Muslim, you should ___
A. report him to your parents
B. demand payment
C. forgive him
D. report him to the teacher

70. The Prophet of Allah who was swallowed by fish was prophet ___
A. Idris B. Yunus
C. Nuh D. Swaleh

71. Prayers for the eclipse of the sun are known as ___
A. Khusuf B. Duyuth
C. Qubliya D. Kusuf

72. Mixing good quality and bad quality goods in order to make more profit is called ___
A. hoarding
B. israf
C. adulteration
D. haram

73. One of these is not a good reason for paying zakat;
A. to clean our money
B. to show that we like the poor
C. to make the poor happy
D. to clean our hearts

74. The Prophet once said, "None shall enter paradise except the ____"
A. parents
B. sahaba
C. muslims
D. clean

75. Which one of the following is not found in Surah AL - ALAQ?
A. He created man from a clot of blood
B. Read, in the name of your Lord
C. It was revealed in the night of power
D. Has taught you the use of pen

76. Surely we have created man in the best moulds. This comes from ___
A. Inshirah B. Tiyn
C. Humazah D. Fiyl

77. From the pillar of Ihsan, Muslims learn that they should ___
A. be ready for the day of Judgment
B. warn wrong doers
C. give guidance to mankind
D. show man that He is the creator

78. The belief in the day of Judgment encourages Muslims to ___
A. help others
B. work for peace
C. practice righteousness
D. ensure equality

79. Which one of the following statements is **correct** on Islamic Tradition for maintaining cleanliness?
A. Wearing of earrings by men and women
B. Shaving and plucking of armpits
C. Changing the colour of hair
D. Keeping of nails and hair

80. Which one of the following statements is **not** true about zakah?
A. It can be given to one's parents
B. It can be given to poor students
C. It is paid on cattle
D. It is a form of worship

81. Which one of the following sunnah fasts is observed IMMEDIATELY after Ramadhan?
A. Al-Beidha
B. Ashura
C. Taasua
D. Sitatul Shawwal

82. Which one of the following acts is considered to be haram during Hajj?
A. Covering the head for a man
B. Eating tinned food
C. Leaving the face bare for women
D. putting on unsewn clothes

83. Which one of the following statements is **true** about the books of Allah?
A. Their contents have been changed
B. Their messages were for particular people
C. They were written by Prophets themselves
D. They contain similar messages

84. Which one of the following statements gives the **most** important function of a mosque?
A. It is a Centre of worship and learning
B. It is a place where marriages take place
C. It is a place where Janaza prayers are performed
D. It is a place for religious discussions

85. Which one of the following terms is uttered by a Muslim when making a promise?
A. Bismillah
B. Subhanallah
C. Insha Allah
D. Alhamdulillah

86. The Prophet said, "Cleanliness is part of faith." The Prophet was referring **mainly** to the cleanliness of
A. the body, mind, deeds and environment
B. home environment
C. drinks and food
D. the body, clothes, food and drink

87. Which one of the following activities Is the BEST Jihad?
A. Protecting Islamic places of worship
B. Winning converts to Islam
C. Fighting against evil
D. Supporting daa'wah work

88. Halima's husband has died. She should observe eddat for ____
A. forty days
B. four months and four days
C. four months
D. four months and ten days

89. The **most** urgent task faced by the Prophet immediately after his migration to Madina was ___
A. settling the Muhajirun
B. building a mosque
C. signing a peace treaty with the Jews
D. waging a war against the Quraish

90. "I am leaving two things, the Qur'an and my sunnah, if you hold fast to them, you will never go astray." These words were said by the Prophet during
A. Al - Hijra
B. Conquest of Makkah
C. Hijjatul wida (farewell)
D. Battle of Badr