# STD 6 - YEAR 2020

# SOCIAL STUDIES & C.R.E

*Time: 1hrs 40 min*

***READ THESE INSTRUCTIONS CAREFULLY.***

1. You have been given this question paper and a separate answer sheet. The question paper contains 50 questions.
2. Make sure that you have written on the answer sheet.
   *(i) Your name* *(ii) Name of your school*

**PWAKA AREA**

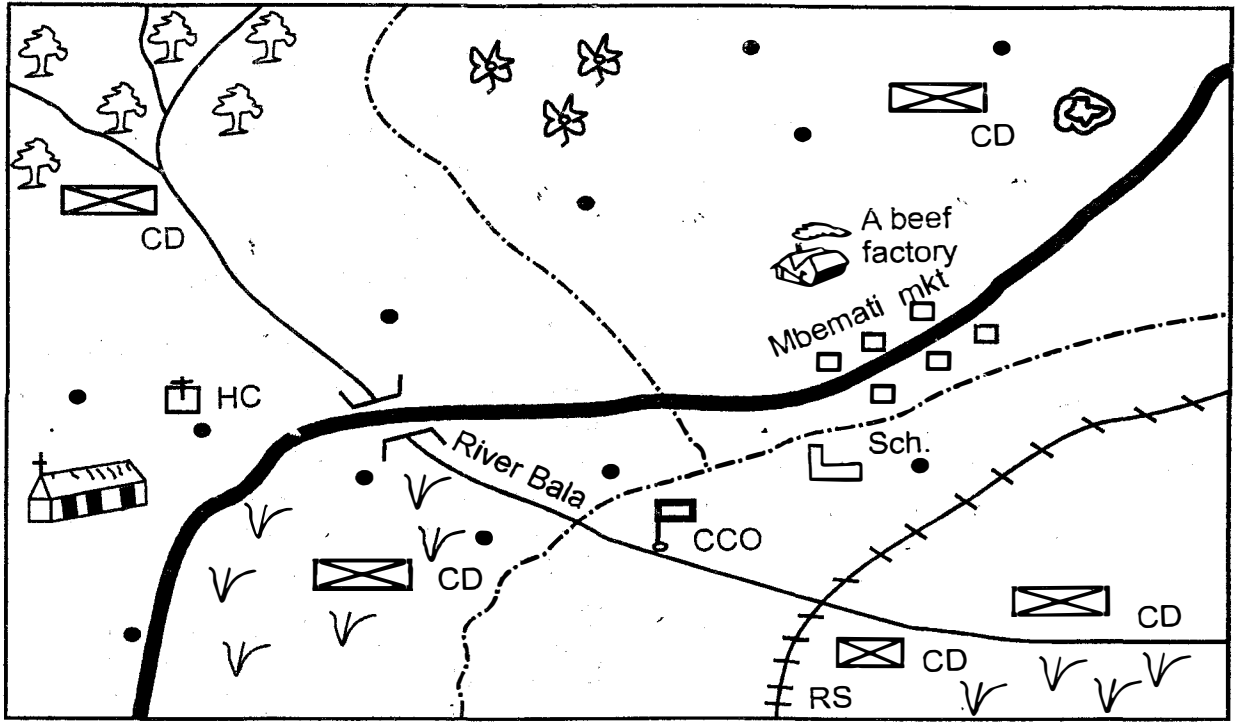


**Scale Key** 0 1 2 3 4 5 6 7 8 9 10 11 12 13 14 KM

| | | | | | | |
|---|---|---|---|---|---|---|
| County boundaries | Cattle Dip | School | Permanent buildings | | | |
| Health Centre | Tarmac road | Bridge | Grass | Forest | Quarry | |
| Pyrethrum | Church | RS- Railway Station | Railway | County Commissioner's Office | | |

***Study the map of Pwaka area and answer questions 1 - 7***

1. People of Pwaka area are **mainly**
   A. Hindus B. Pagans
   C. Christians D. Muslims
2. Which one of the following economic activities is **not** carried out in Pwaka area?
   A. Crop growing
   B. Fishing
   C. Keeping livestock
   D. Transportation
3. The **main** means of transport in Pwaka area is
   A. road transport
   B. air transport
   C. railway transport
   D. water transport
4. What evidence in the map shows that Pwaka area is an administrative centre?
   A. A railway station
   B. A Chief's camp
   C. County Office
   D. A police station

5. What is the direction of the quarry from the church?
A. South West B. North East
C. West D. East

6. The **main** cash crop grown in Pwaka area is
A. beans B. pyrethrum
C. sugarcane D. maize

7. River Bala flows towards the
A. East B. West
C. South D. North

8. Three of the following belong to the Mijikenda group. Which one does **not**?
A. Duruma B. Jibana
C. Kauma D. Taita

9. The famous hot springs of lake Bogoria is located in which county?
A. Laikipia B. Baringo
C. Nakuru D. Kericho

10. Which one of the following is a service industry?
A. Bakery B. Car manufacture
C. Banking D. Tea factory

11. Which of the following countries in East Africa is **correctly** matched with its capital city?
A. Ethiopia → Khartoum
B. South Sudan → Dodoma
C. Somalia → Mogadishu
D. Tanzania → AddisAbaba

12. Where in Kenya is soda ash mined?
A. in the Kerio valley
B. on lake Magadi
C. on lake Turkana
D. along the Coast

13. Three of the following are elements of a good citizen. Which one is **not**?
A. Tribalism B. Patriotism
C. Obedience D. Loyalty

14. The instrument used to measure the amount of rainfall is called
A. windvane B. anemometer
C. raingauge D. windsock

15. Elections in Kenya come after
A. 10 years B. 5 years
C. 15 years D. 8 years

16. The money which the government collects from its citizen for the expenditure is called
A. income B. fines
C. revenue D. grants

17. What is subsistence farming?
A. Growing crops and trees together
B. Growing crops and keeping animals
C. Growing food for home consumption
D. Growing food for sale

18. Which Tanzanian leader led the Maji Maji rebellion in Southern Tanganyika?
A. Abushiri Bin Salim
B. Chief Mkwawa
C. Chief Mivambo
D. Kinjiketile Ngwale

19. Which one of the following is **true** about maize growing in both Kenya and Tanzania
A. in both countries farmers use hired labourers
B. In both countries maize is grown by small scale farmers
C. In both countries farmers use machines in most of the operations
D. In both countries maize is grown in plantations

20. Which one of the following communities participated in the long distance trade in the 19th Century?
A. Abagusii B. Agikuyu
C. Maasai D. Akamba

21. The following are rivers found in Kenya. Which one does not support an irrigation scheme?
A. River Perkerra B. River Athi
C. River Nzoia D. River Tana

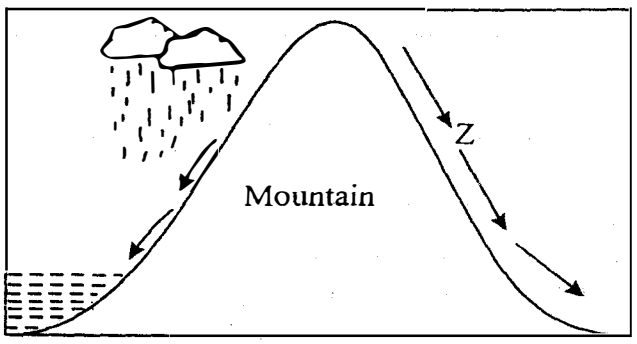

***Use the diagram below to answer questions 22 - 23***

22. The **main** economic activity **likely** to be practised on the side of the figure marked **Z** is
A. mining B. dairy farming
C. pastoralism D. fishing

23. Which one of the following towns is **likely** to experience the above type of rainfall?
A. Kilifi B. Kisumu
C. Kampala D. Naivasha

52. Which of these lakes is found in the Western branch of the Rift valley?
A. Lake Victoria B. Lake Albert
C. Lake Manyara D. Lake Natron

53. Which of these groups consists only of pastoral communities?
A. Rendille and the Abaluhyia
B. Somali and the Samburu
C. Gusii and Mijikenda
D. Boran and the Agikuyu

54. Which kind of rainfall is usually accompanied by thunder storms and lightening?
A. Cyclonic B. Convectional
C. Orographic D. Relief

55. A group of people related by blood or marriage forms a
A. an age- group B. a family
C. clan D. generation

56. The official language of the Ethiopian people is
A. Tigre B. Cushitic
C. Amharic D. Arabic

57. The government carries out a population census **mainly** to
A. know the population growth rate in a country
B. be able to plan for the people's needs
C. know the number of births
D. know the number of deaths

58. The Konza- Magadi railway branch is mainly used in transporting
A. flourspar B. diatomite
C. soda ash D. limestone

59. Who among the following personalities resisted British rule?
A. Koitalel arap Samoei
B. Nabongo Mumia
C. Mkwawa
D. Kinjeketile Ngwale

60. What is the minimum age required in order for a Kenyan citizen to vote?
A. 35 years B. 18 years
C. 21 years D. 20 years

## SECTION B
## CHRISTIAN RELIGIOUS EDUCATION

61. Which one of the following statements explains why human beings are special as compared to the rest of God's creation?
A. They are like God and they resemble Him
B. He was the only one created on earth
C. They were placed in the garden of Eden
D. They had many children

62. The parents of Moses were _____and____
A. Cain, Abel B. Amram, Jochebed
C. Isaac, Rebecca D. Naomi, Elikana

63. Who among the following was killed because of his faith
A. Amos B. Elijah
C. Stephen D. Moses

64. God called Abraham when he was still living in
A. Ur B. Canaan
C. Egypt D. Haran

65. Who among the follwoing people was rescued from floods
A. Moses B. Abraham
C. Noah D. Joseph

66. Which one of the following mountains did God give the Israeelites the ten commandments?
A. Sinai B. Nebo
C. Ararat D. Carmel

67. Which one of the following books is the in the old testament?
A. Psalms B. Matthew
C. Romans D. Revelation

68. When king Herod wanted to kill baby Jesus, Joseph and Mary went to hide in
A. Jerusalem B. Egypt
C. Bethlehem D. Nazareth

69. Who among the following people told Jesus that Lazarus was sick
A. Lydia and Martha
B. Dorcas and Lydia
C. Martha and Mary
D. Dorcas and Mary

70. In which place did Jacob dream of a stairway from heaven to earth
A. Bethel B. Jericho
C. Midian D. Jerusalem

71. Which commandment was broken by king Ahab and his wife Jezebel?
A. 7th B. 5th
C. 6th D. 10th

72. In the parable of the sower, the seeds represents
A. God
B. Soil
C. People who hear the word and satan takes it away
D. word of God

73. The following are fruits of the Holy spirit **except**
A. humility B. goodness
C. joy D. faith

74. The first passover took place in_____
A. Egypt. B.Jerusalem
C. Canaan D. Galilee

75. The following are values needed during the breaking of bread **except**
A. patience B. tolerance
C. dishonesty D. thankfulness

76. In the miracle of feeding the five thousand peole, Jesus showed that
A. He had alot of bread
B. He wanted to give them bread
C. He cares for our physical needs
D. He wanted to imrpess them

77. What gifts were presented to Jesus by the wisemen?
A. Gold, myrr and frankincense
B. Frankincense, silver and gold
C. Bronze, gold and myrrh
D. Silver, gold

78. Who among the following people helped Jesus to carry the cross
A. Judas
B. Peter
C. Simon of Cyrene
D. Joseph of Arimathea

79. Who denied Jesus three times?
A. John
B. Thomas
C. Simon Peter
D. Judas Iscariot

80. The commandment that tells us to respect our parents promises us
A. a lot of wealth
B. happy life
C. long life
D. good educaiton

81. The disciples of Jesus who were brothers were
A. John and James
B. Judas and John
C. John and Peter
D. John and Andrew

82. Which of the following is the **best** way to use our free time?
A. Working in our shambas
B. Visiting and helping the needy
C. Watching T.V
D. Visiting friends

83. John a std 7 boy found some money in the field. What was the **best** thing for him to do
A. share the money with friends
B. hide and buy things for himself
C. keep and give his mother at home
D. give the money to the teacher on duty to find the owner

84. John is a christian. He is a class six pupil whose house got burnt during the clashes. How can John help bring light to the world?
A. Show love to the people who burnt their home
B. Ask God to punishe the people who burnt their home
C. Hate the people who burnt his house
D. Change his name so he is loved by their neighbours

85. Three of the following are good deeds Christians do to attract people to come to Jesus Christ. Which one is **not**?
A. accepting only christians in their homes
B. share food and clothes with the needy people
C. visit and pray for the sick people
D. visiting prisoners in prison

86. Which one of the following is not a result of irresponsible boy/girl relationship?
A. Teenage pregnancy
B. HIV and AIDS
C. Happiness in the family
D. Sexually transmitted diseases

87. Simon Peter denied Jesus _____times.
A. four B. three
C. two D. five

88. Why did people comlain when Jesus had a meal with Zaccheaus?
A. He was a thief
B. He was a tax collector
C. He was a sinner
D. He was a short men

89. As christians we should imitate Jesus Christ as a perfect leader by
A. loving those who hate us
B. telling lies
C. hating those who hate us
D. beating our enemies

90. Jesus used stories with hidden meaning to teach the word of God. The stories were called
A. proverbs B. songs
C. riddles D. parables

24. The area around the lakes and highland regions of Eastern Africa have
A. dense population
B. low population
C. medium population
D. sparse population

25. The following are functions of a certain mineral
*i) It is used in the preservation of food*
*ii) Used in the baking and canning industries*
*iii) Used in the preparation of some medicine*
*iv) It is used in paper industry*
The mineral described above is
A. diatomite B. salt
C. soda ash D. fluorspar

26. Mekatilili wa Menza and Koitalel arap Samoei had one thing in common. It was that
A. they were both long distance traders
B. they welcomed the colonial power in their territories
C. they both originated from the same area
D. they resisted the Europeans invasion in their communities.

27. Which one of the following combinations shows the plains found in North Eastern Kenya?
A. Bokhol, Kaputei and Ngoso
B. Bilesha, Sardindiba, Awara
C. Awara, Lotikipi, Bokhol
D. Lotikipi , Kerio, Loita

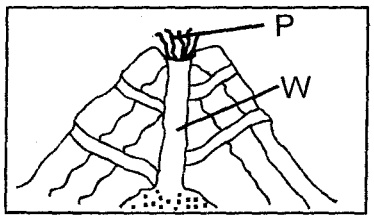

***Use the diagram below to answer questions 28 - 30***

28. The lake marked **P** can be grouped as
A. a rift valley lake
B. a crater lake
C. faulting lake
D. a downwarping lake

29. The part marked **W** is called a
A. larva B. crater
C. vent D. cohelet

30. Which one of the following mountains was **not** formed through the above process?
A. Mt. Kilimanjaro
B. Mt. Kenya
C. Mt. Longonot
D. Ruwenzori mountains

31. The illegal hunting of wild animals is called
A. hunting B. insecurity
C. poaching D. terrorism

32. Three of the following are ways in which people can become citizens of Kenya. Which one is **not**?
A. By recommendation
B. By naturalization
C. By registration
D. By birth

33. Which of the following gives the correct meaning of wildlife?
A. It is the plants and birds found in the forest
B. Its the plants, birds, insects and animals found in their natural surroundings.
C. The wild animals only
D. The plants,insects and birds only

34. Which of the following countries of Eastern Africa lie in the Northern hemisphere?
A. Kenya and Ethiopia
B. Uganda and Tanzania
C. Sudan and Eritrea
D. Djibouti and Somalia

35. Three of the following statements are true about lines of longitude. Which one is **not**?
A. Longitudes are parallel lines
B. Longitudes are used to calculate time
C. Longitudes are numbered East and West
D. Longitudes meet at the North and South poles

36. The following describe a traditional leader in Kenya.
*i) Was a long distance trader*
*ii) Prophesied about the construction of the railway in his area*
*iii) Was a medicineman*
*iv) He died in 1904*
Who was this leader?
A. Waiyaki wa Hinga
B. Koitalel Arap Samoei
C. Masaku
D. Mekatilili wa Menza

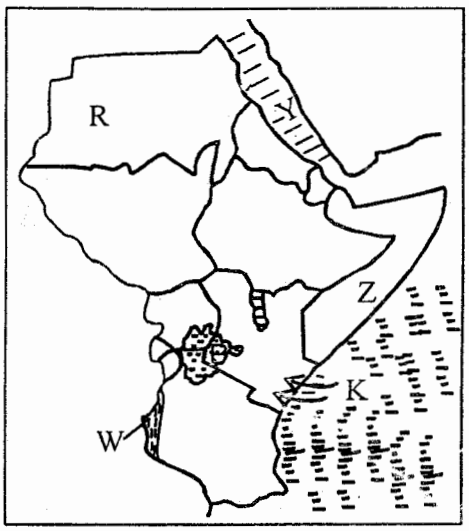

***Use the map of Eastern Africa to answer questions 37 - 41***

**37.** The capital city of the country marked **R** is
A. Dodoma B. Mogadishu
C. Khartoum D. Asmara

**38.** The water mass marked **Y** is
A. Indian ocean B. Mediterranean sea
C. lake Tana D. Red sea

**39.** The group of people who followed the route marked **K** during their migration were
A. long distance traders
B. farmers
C. traders
D. pastoralists

**40.** The lake marked **W** is called
A. lake Malawi B. lake Tanganyika
C. lake Kivu D. lake Chad

**41.** Which of the above countries is **not** crossed by the equator?
A. Tanzania B. Uganda
C. Somalia D. Kenya

**42.** The **best** way of encouraging people in Kenya to obey the law is by
A. educating people on the importance of observing the law
B. employing more police officers to enforce the law
C. rewarding people who obey the law
D. keeping the law breakers in prison

**43.** Three of the following are benefits of forests. Which one is **not**?
A. They encourage soil erosion
B. They protect sources of water
C. They provide employment opportunities to many people
D. They are a home of wildlife

**44.** The North- Eastern part of Kenya is sparsely populated **mainly** because
A. it has poor roads and no railways
B. it is very hot and there are few towns
C. it has low rainfall and infertile soils
D. it is dry and insecure

**45.** Nabongo Mumia was made a senior chief in 1906 by the colonial powers. The title given to him was
A. Olukuyamba B. Chief Kiruka
C. Head Chief D. Paramount Chief

**46.** Which one of the following is **not** a duty of the County Governor?
A. To coordinate the word of the county administration
B. To initiate development in the county
C. To make laws for the county
D. To head the county executive

**47.** A good citizen should do three of the following **except** one. Which one is it?
A. Hoard goods
B. Have patriotism
C. Be obedient
D. Practise justice

**48.** Miombo woodlands in Central Tanzania is a hostile environment **mainly** because of
A. its poor natural vegetation
B. its cool and dry climate
C. the presence of tsetse flies
D. the presence of the wild animals

**49.** The mouth of the river Nile is in
A. Mediterranean sea
B. Indian ocean
C. The Red sea
D. The lake Victoria

**50.** In which part of Eastern Africa is the mangrove vegetation found?
A. In the Nyika plateau
B. In the plains
C. In the highlands
D. Along the Coast

**51.** Which one of the following was **not** a duty of traditional elders in African societies? They
A. encouraged communities to fight one another
B. helped solving disputes
C. were unmarried men and women
D. helped in protecting the communities as warriors